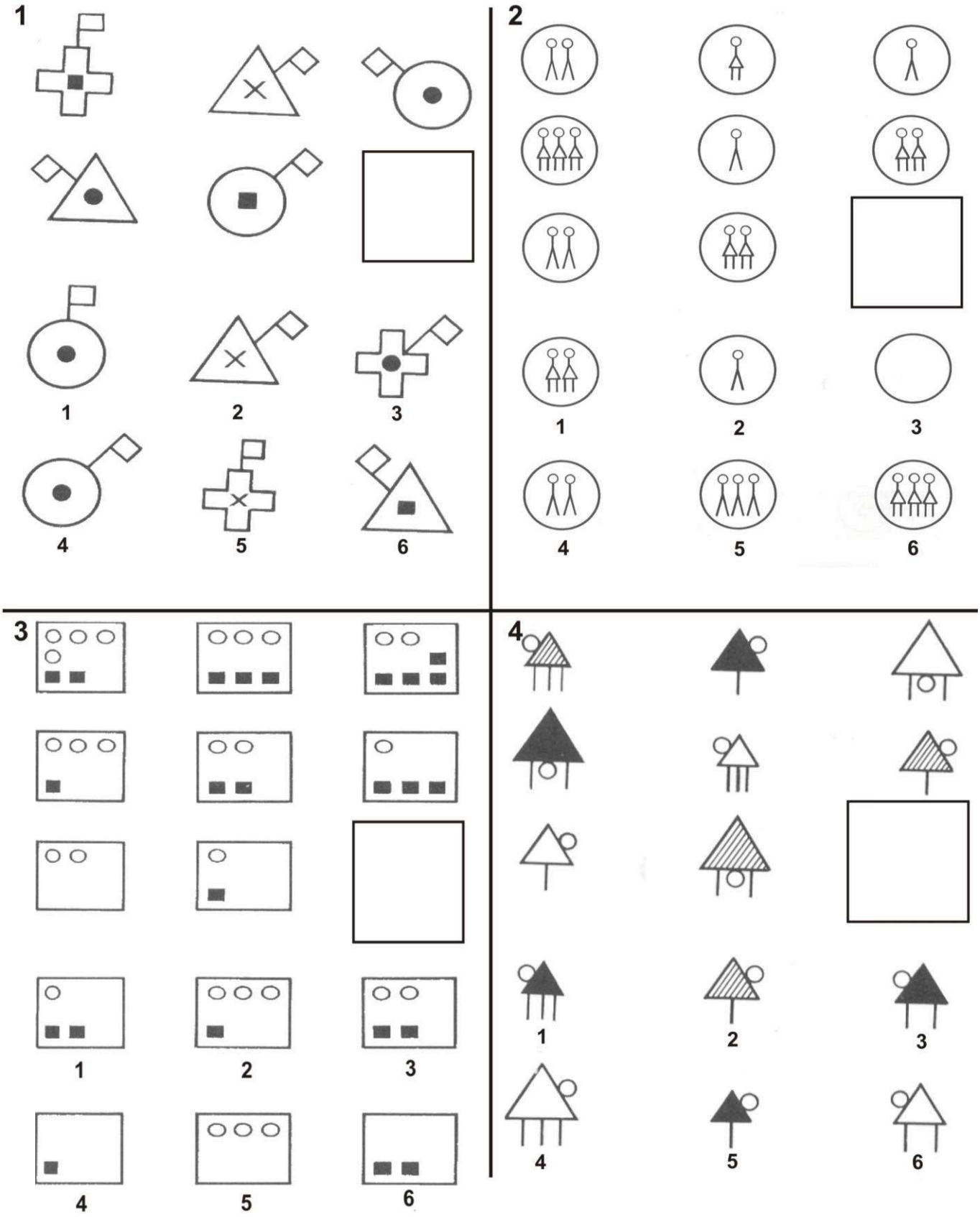

ASSINALE A ALTERNATIVA QUE APRESENTA A FIGURA QUE, POR LÓGICA, PREENCHE O ESPAÇO EM BRANCO DAS QUESTÕES ABAIXO:

ASSINALE A ALTERNATIVA QUE APRESENTA A FIGURA QUE, POR LÓGICA, PREENCHE O ESPAÇO EM BRANCO DAS QUESTÕES ABAIXO:

5

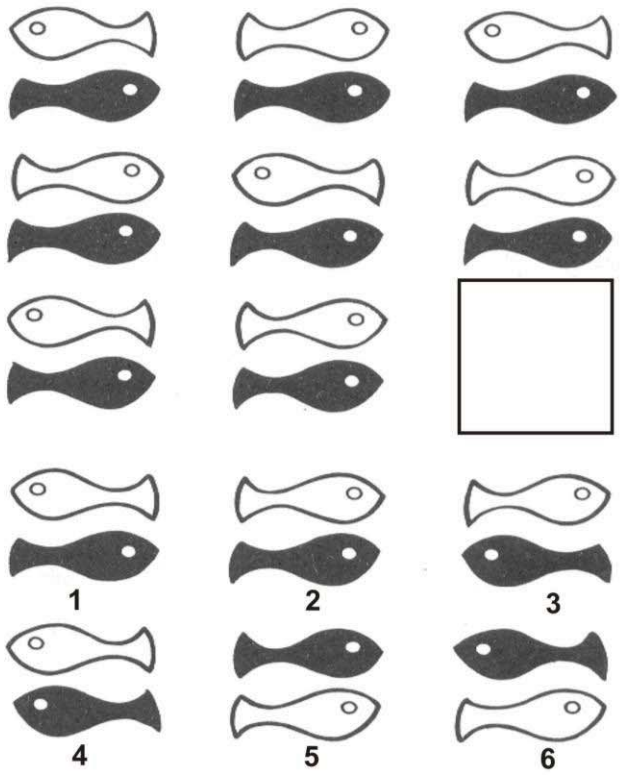

6

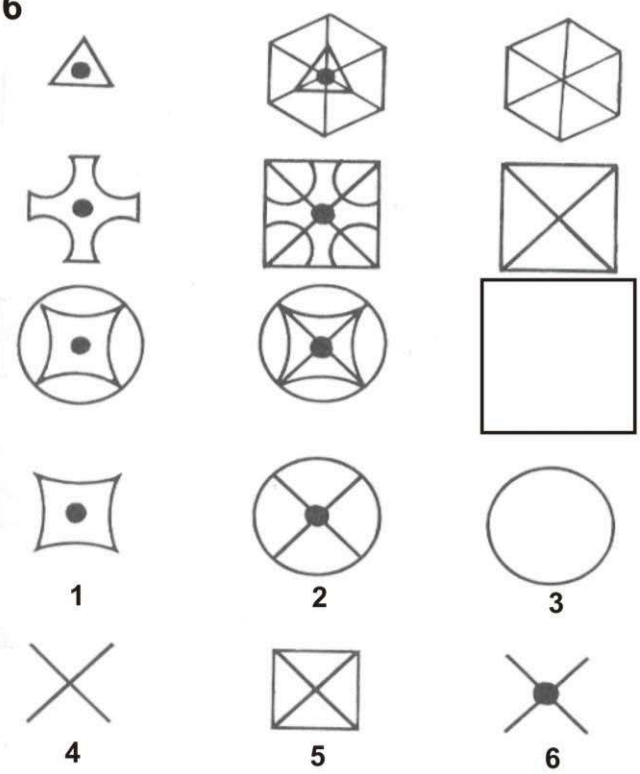

7

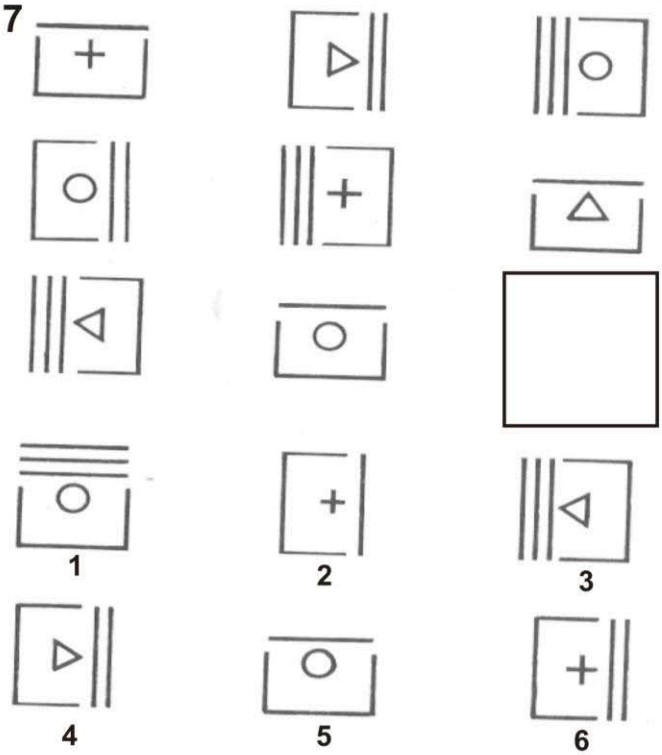

8

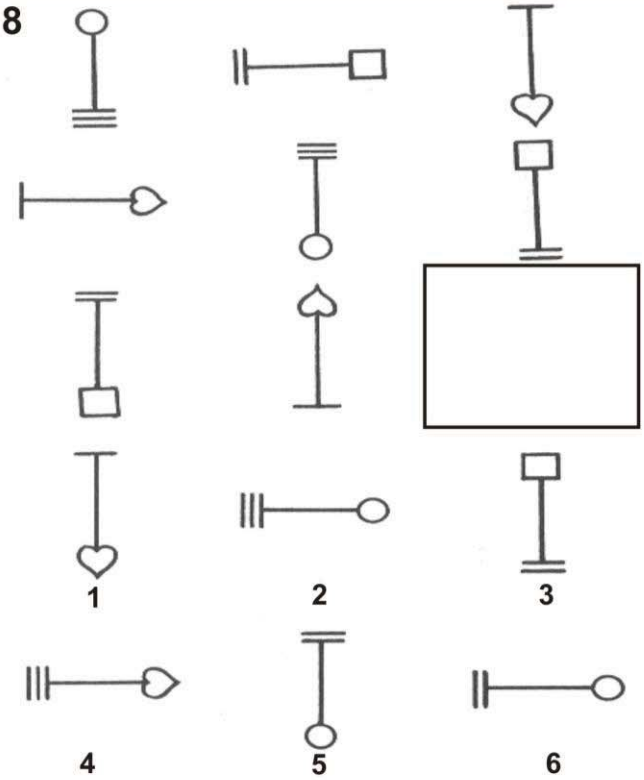

ASSINALE A ALTERNATIVA QUE APRESENTA A FIGURA QUE, POR LÓGICA, PREENCHE O ESPAÇO EM BRANCO DAS QUESTÕES ABAIXO:

9

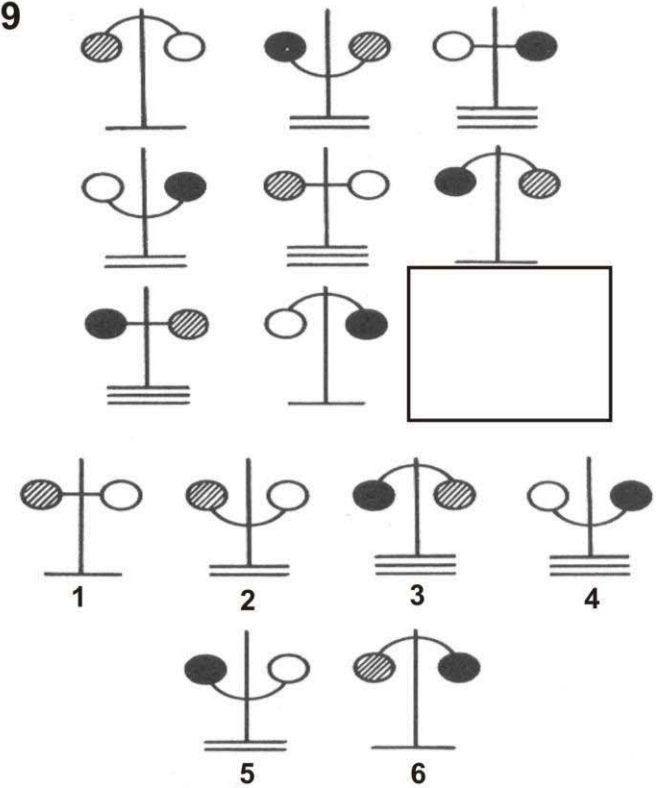

10

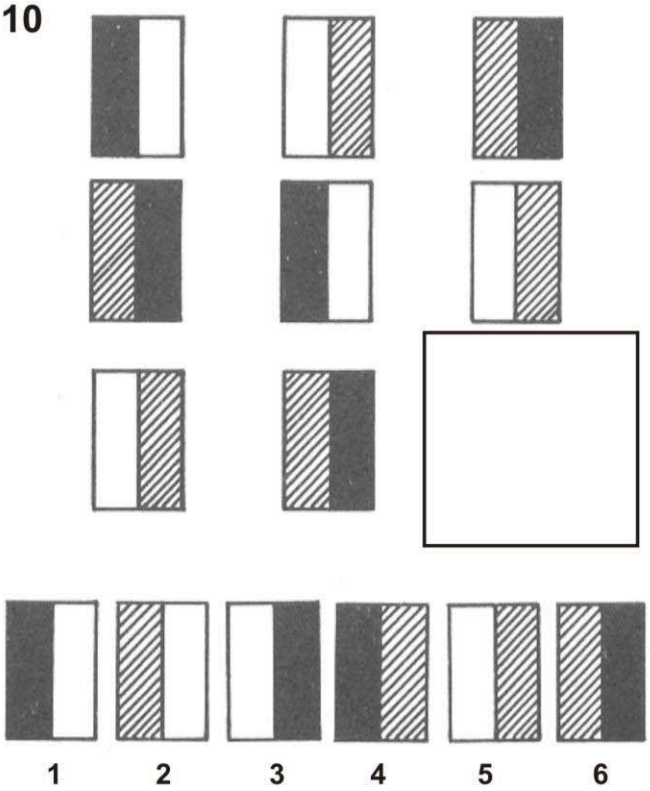

11

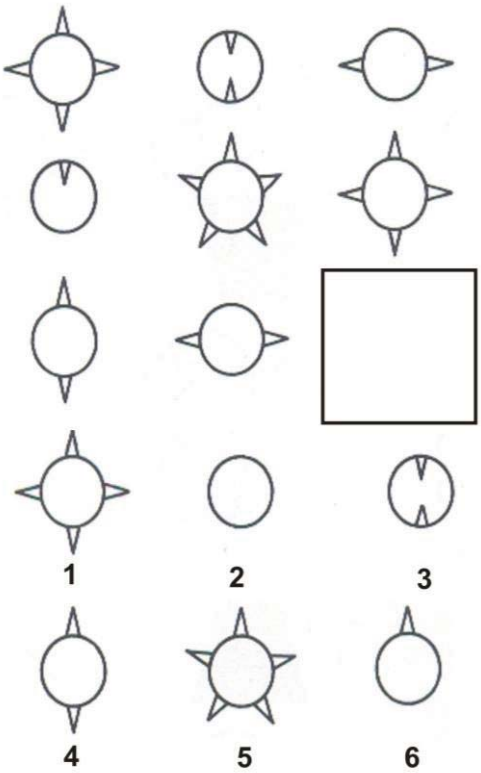

12

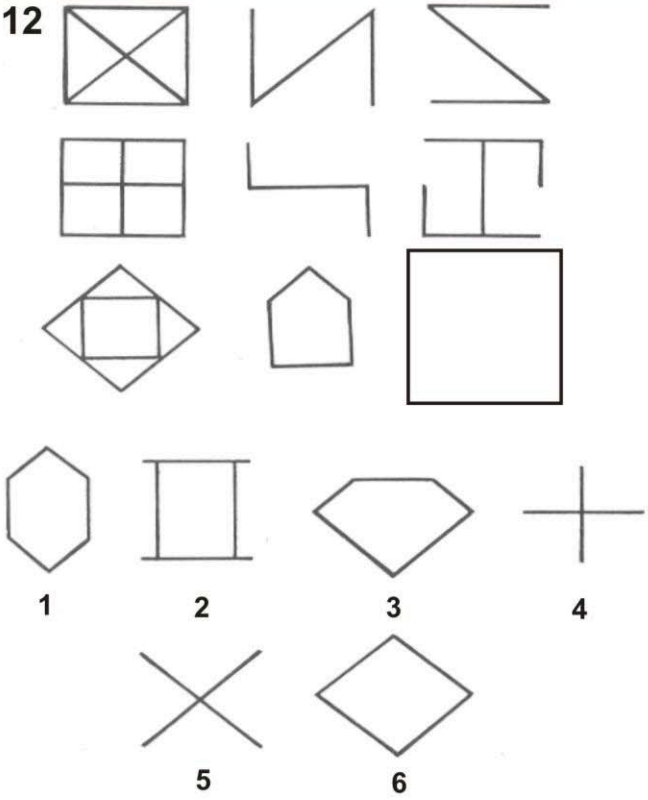

ASSINALE A ALTERNATIVA QUE APRESENTA A FIGURA QUE, POR LÓGICA, PREENCHE O ESPAÇO EM BRANCO DAS QUESTÕES ABAIXO:

13

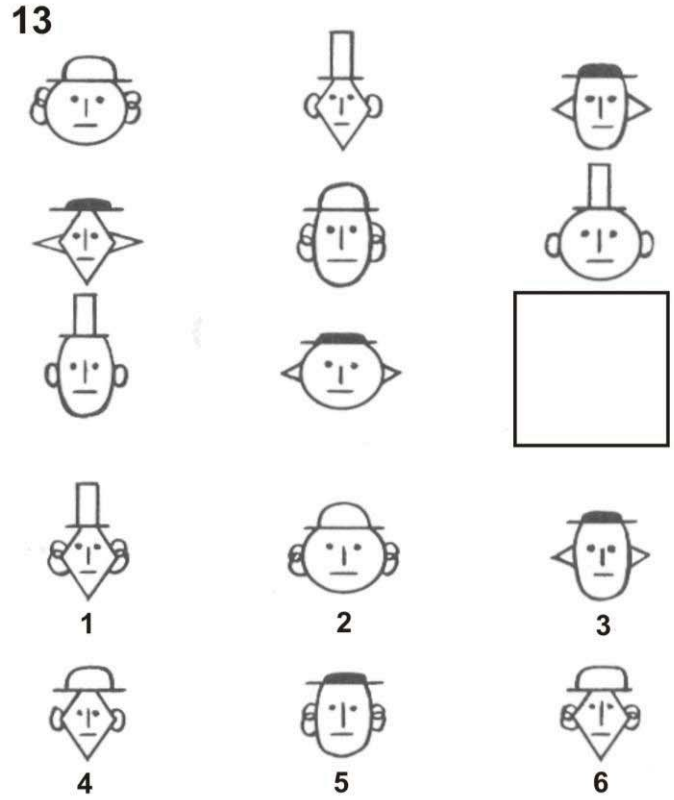

14

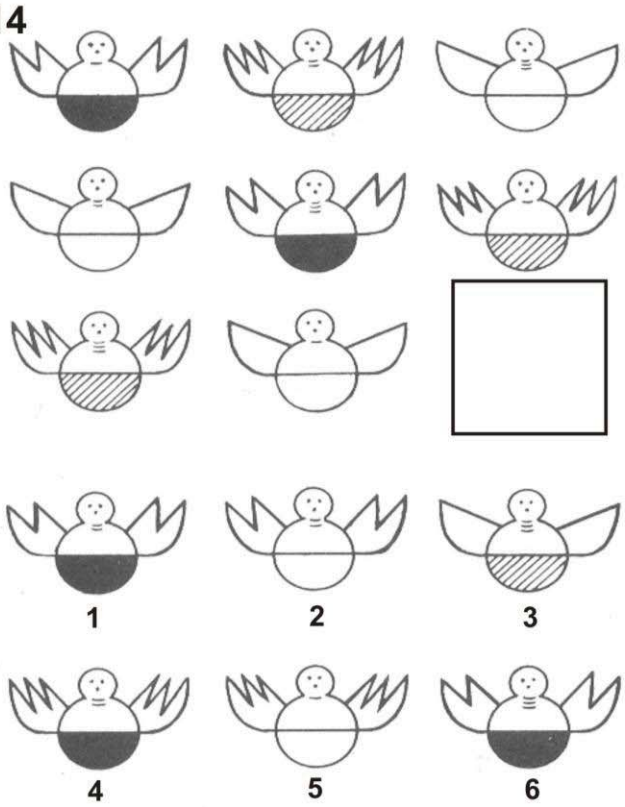

15

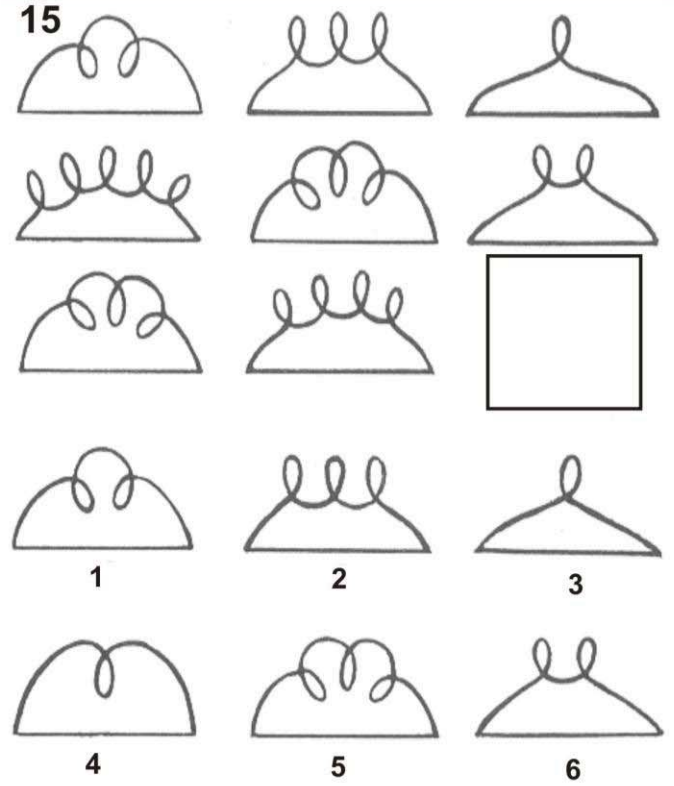

16

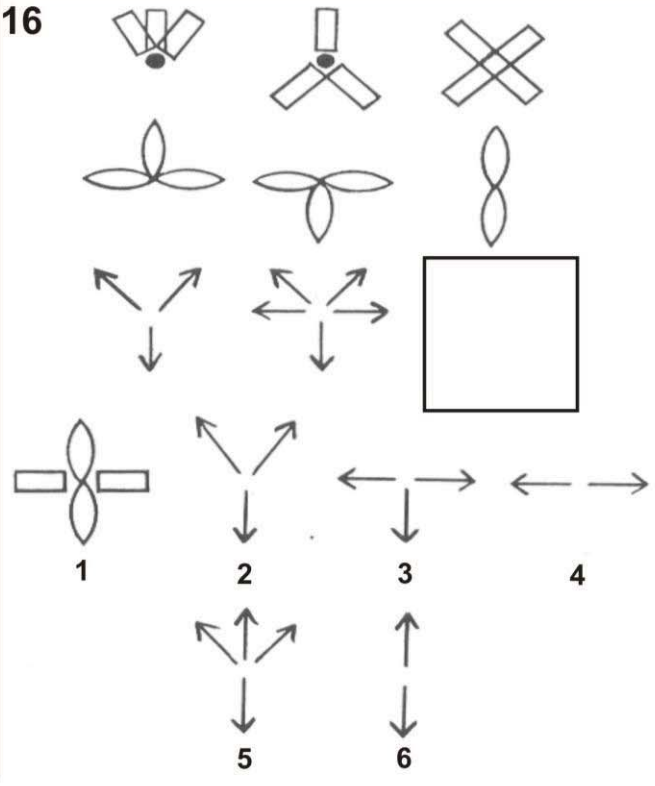

ASSINALE A ALTERNATIVA QUE APRESENTA A FIGURA QUE, POR LÓGICA, PREENCHE O ESPAÇO EM BRANCO DAS QUESTÕES ABAIXO:

17

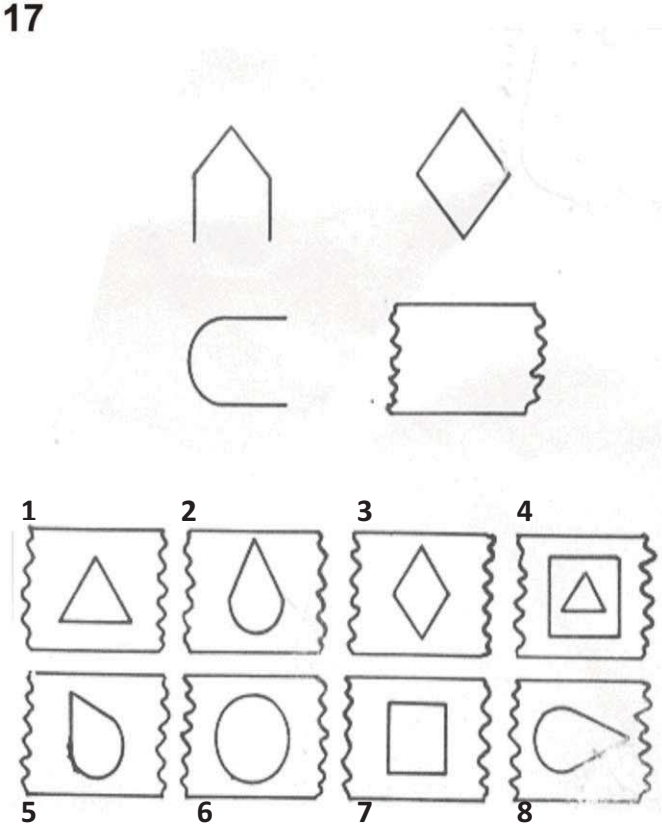

18

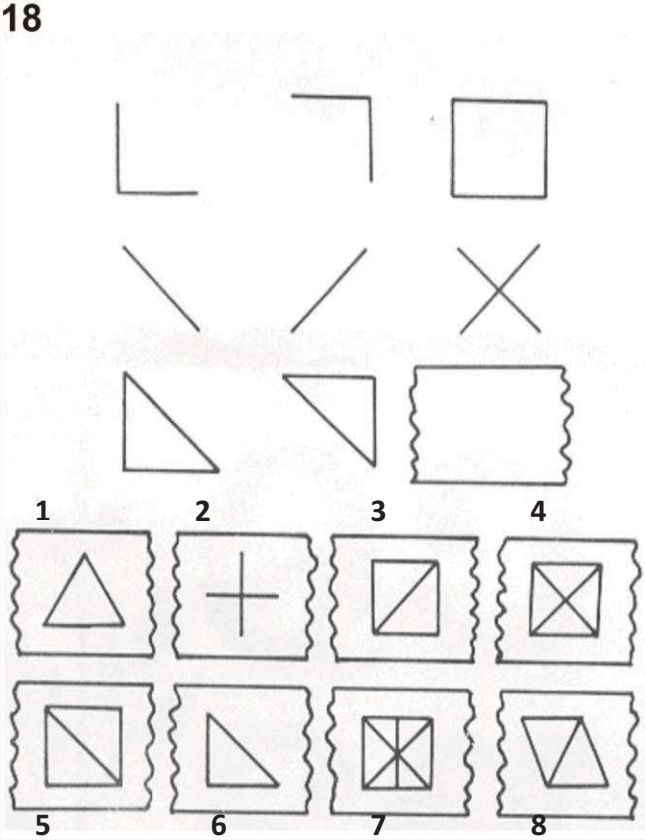

19

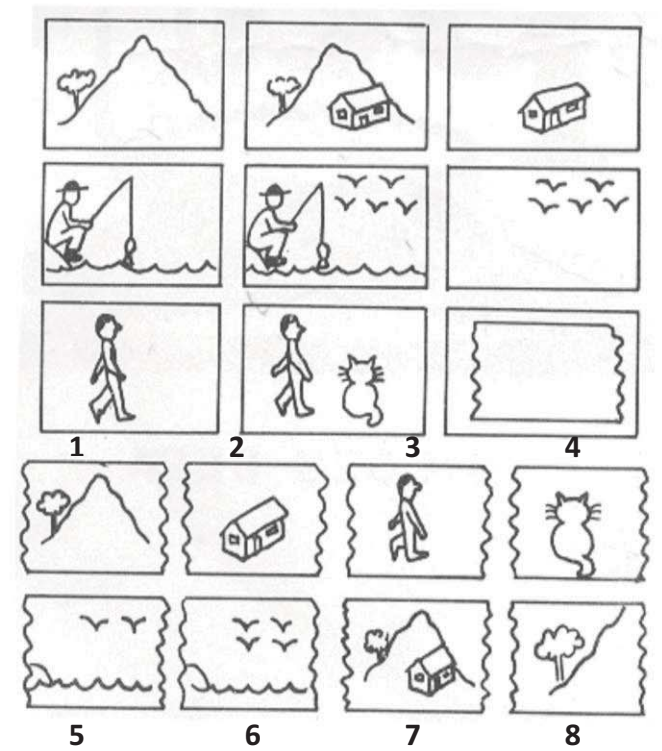

20

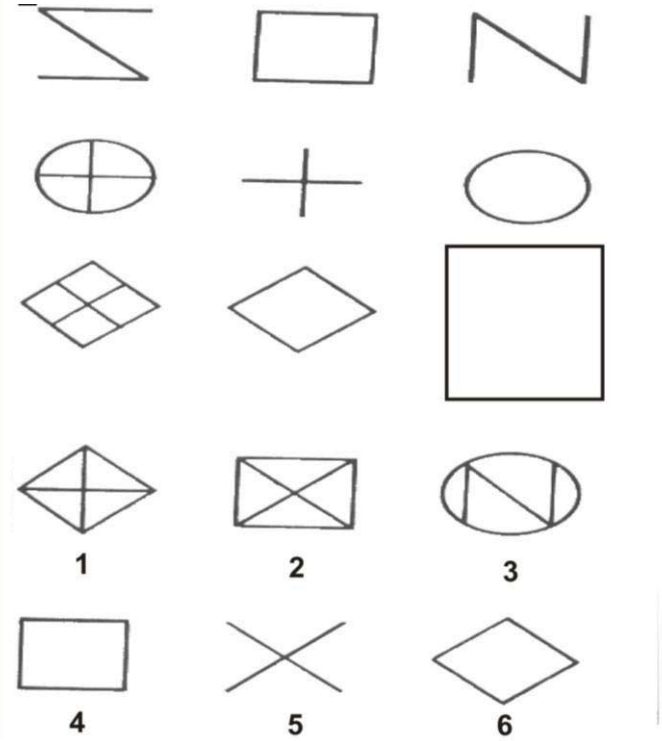